Maestra Marta

NOME_____

VERIFICA DI GEOMETRIA
I POLIGONI

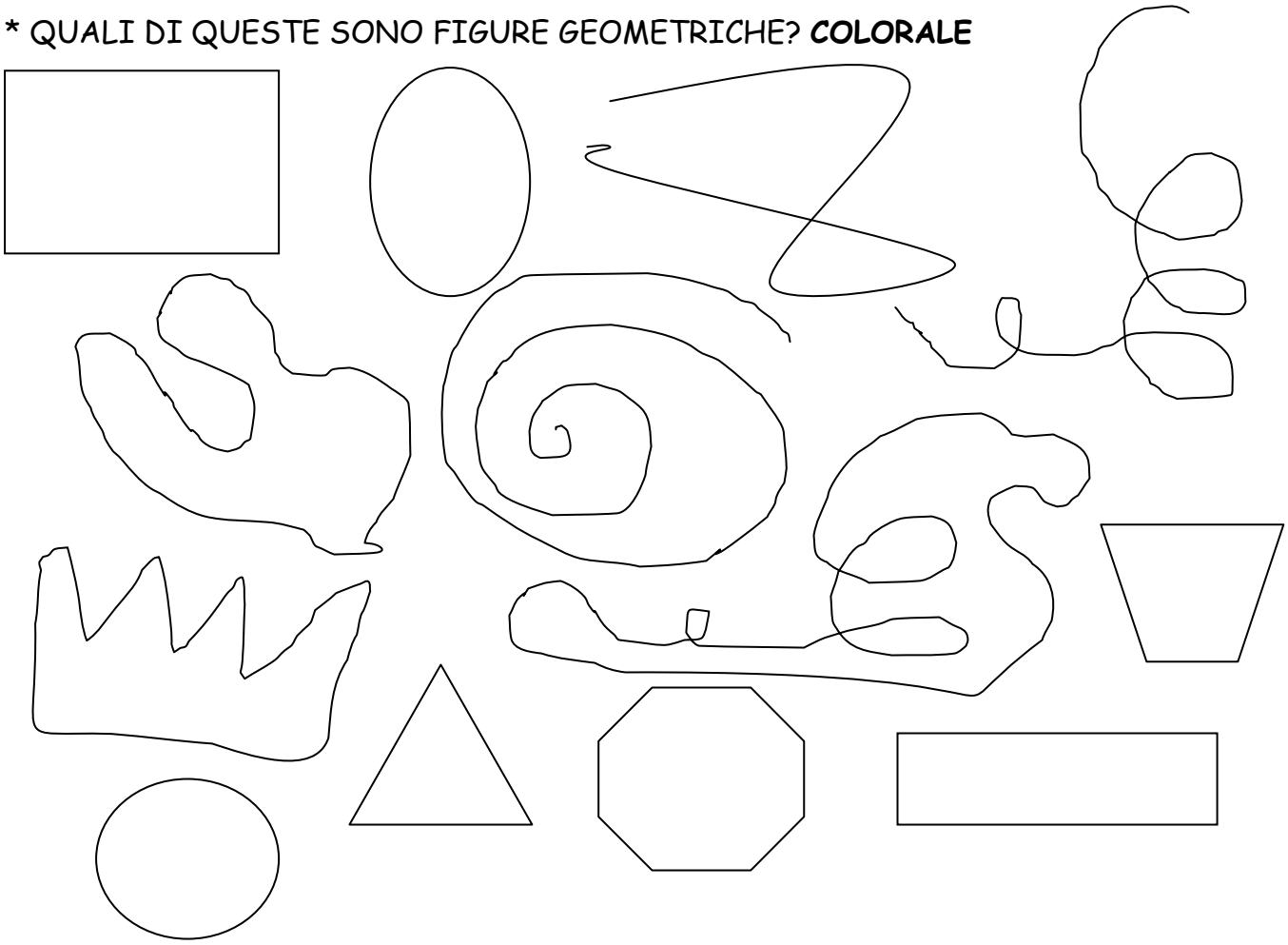

* QUALI DI QUESTE SONO FIGURE GEOMETRICHE? **COLORALE**

* COSE E' UNA FUGURA GEOMETRICA?_____

_____

*COSE E' UN POLIGONO?_____

_____

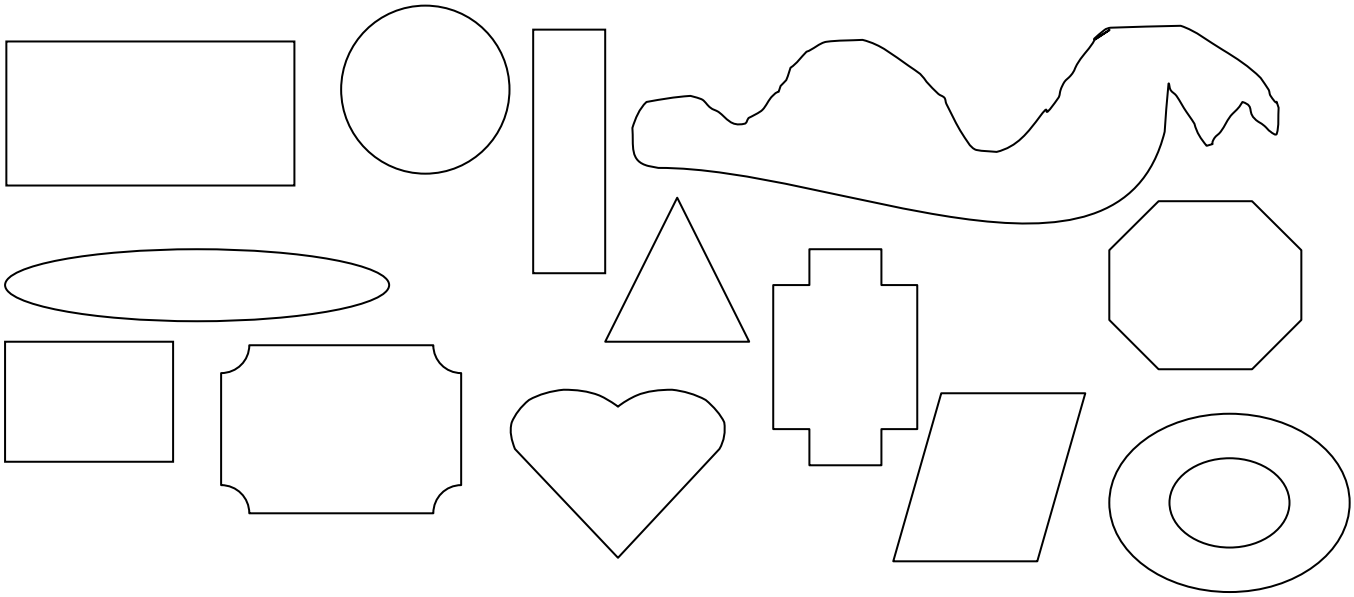

*QUALI DI QUESTE FIGURE SONO POLIGONI? COLORALI

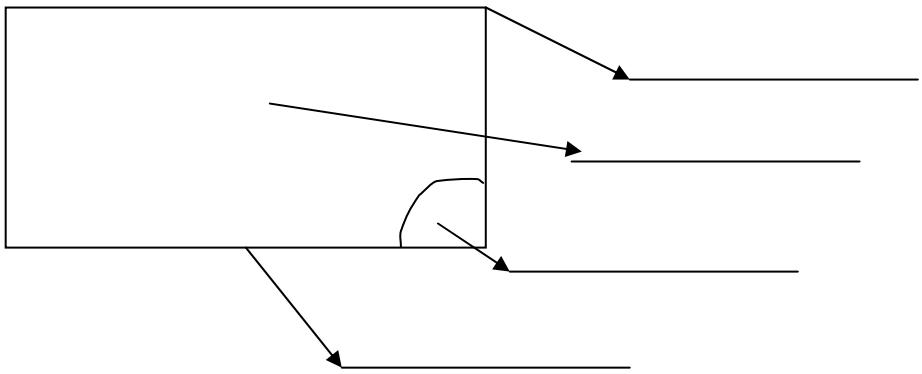

*COME SI CHIAMANO LE PARTI DI UN POLIGONO?

* COME SI CHIAMANO QUESTI POLIGONI? SCRIVILO:

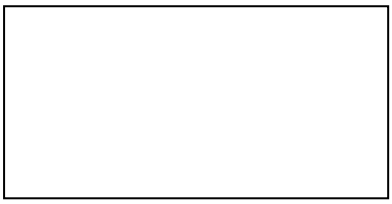

_____

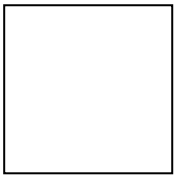

_____

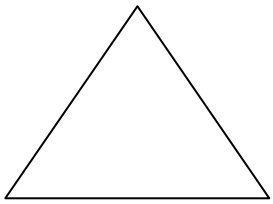

_____

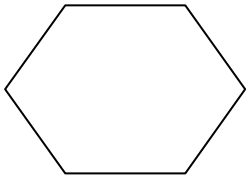

_____

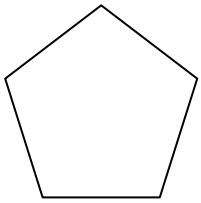

_____

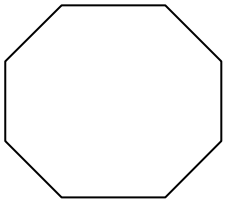

_____

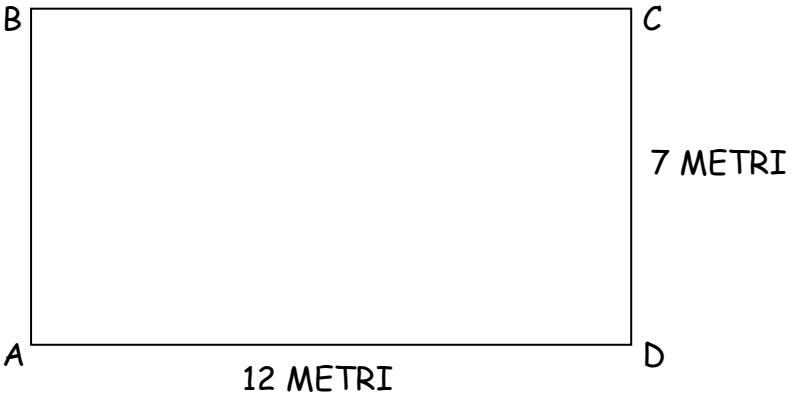

* TROVA IL PERIMETRO DI QUESTA FIGURA:

DATI:

_____

_____

_____

_____

_____

PERIMETRO =_____

RISPOSTA =_____